Under the Sea
I Spy and Count to 20

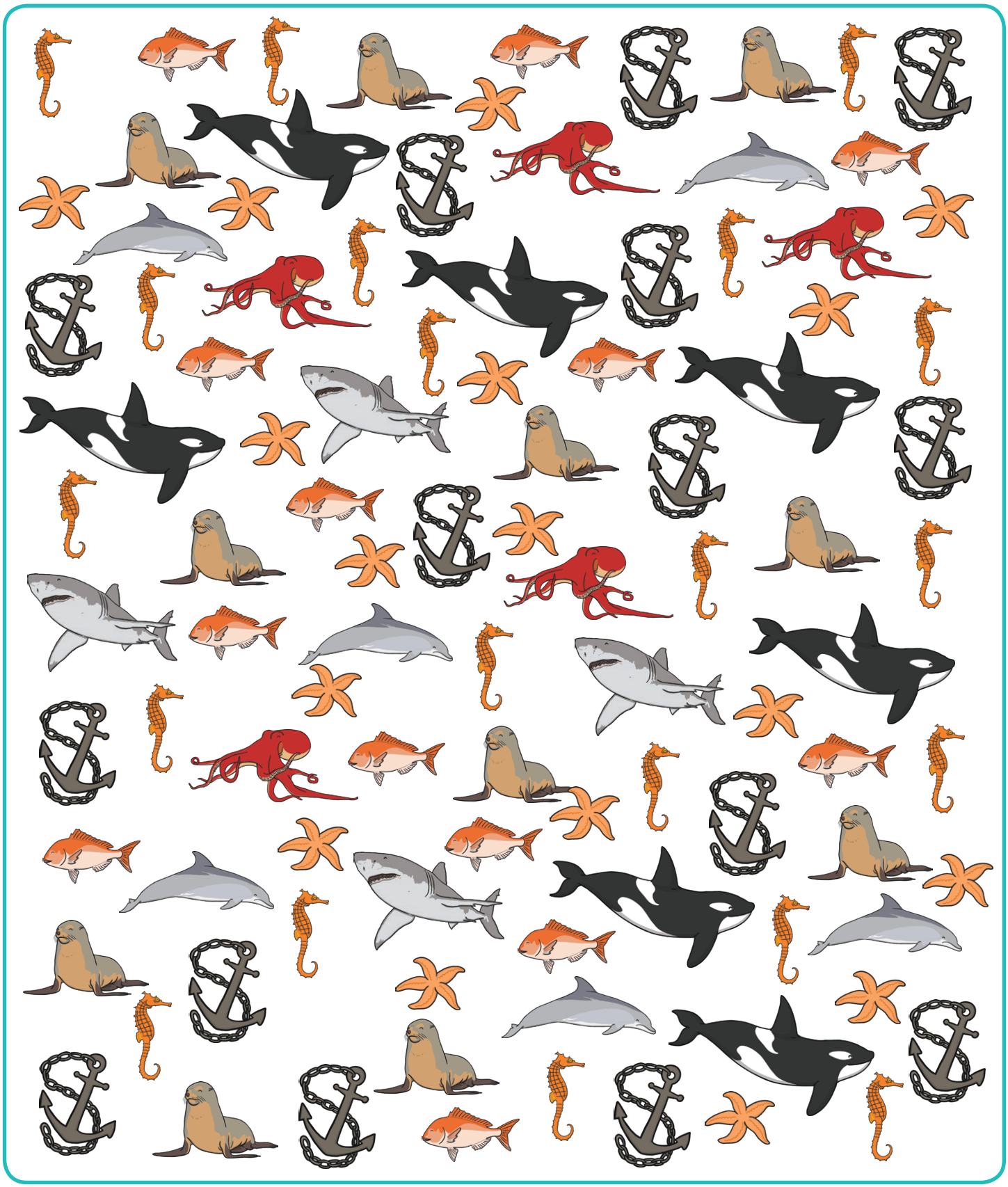

Under the Sea
I Spy and Count Checklist

Count the number of each type of under the sea item and write the numeral in the box.

☐ fur seals

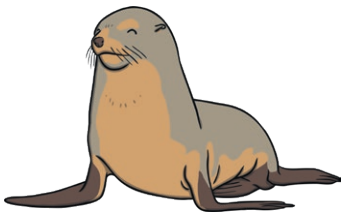

☐ octopus

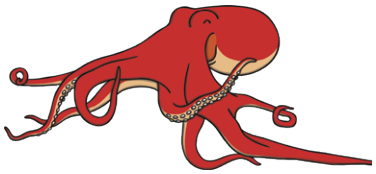

☐ starfish

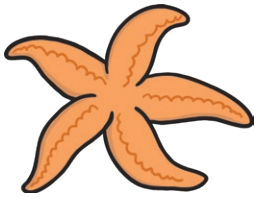

☐ anchors

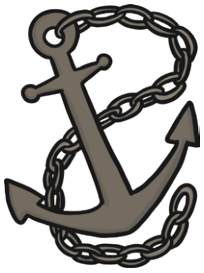

☐ fish

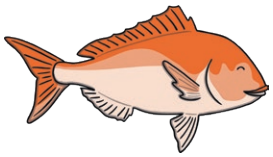

☐ dolphins

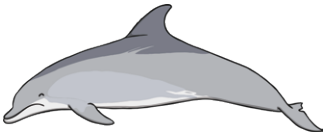

☐ seahorses

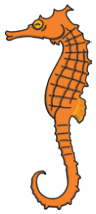

☐ whales

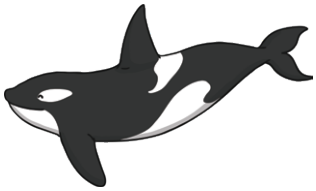

☐ sharks

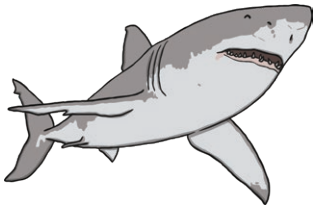

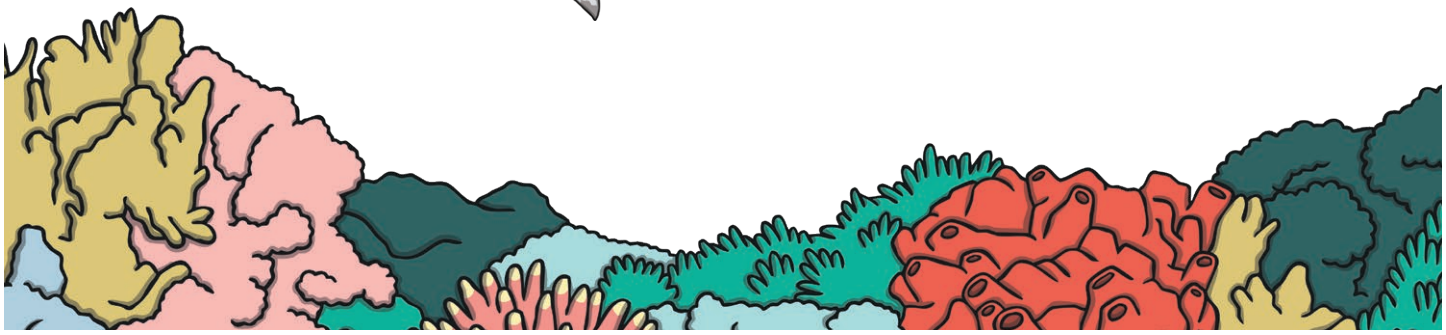

Under the Sea
I Spy and Count Checklist **Answers**

Count the number of each under the sea item and write the numeral in the box.

11	fur seals	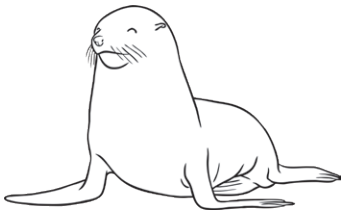	5	octopus	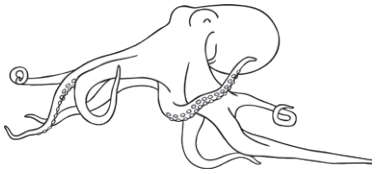
17	starfish	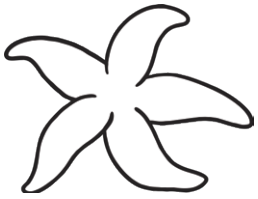	15	anchors	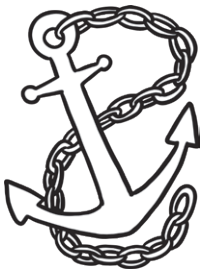
13	fish	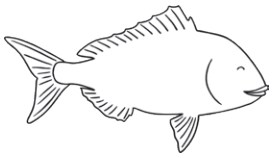	6	dolphins	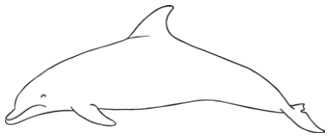
20	seahorses	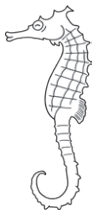	7	whales	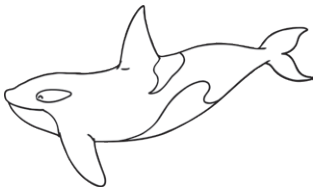
4	sharks	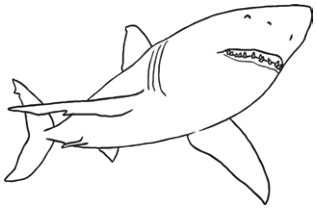			